AUXILIARY VIEWS - ORTHOGRAPHIC DRAWING

WORLD ASSOCIATION OF TECHNOLOGY TEACHERS https://www.facebook.com/groups/254963448192823/ technologystudent.com © 2024 V.Ryan © 2024

QUESTION

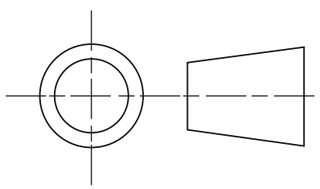

Draw the front, side and auxiliary views, of the 'T' shaped object shown opposite.
Details and dimensions of the object / part are shown on the right.

HELPFUL LINK:
https://technologystudent.com/despro_3/auxil1.html

HELPFUL LINK

THIRD ANGLE PROJECTION

ISOMETRIC

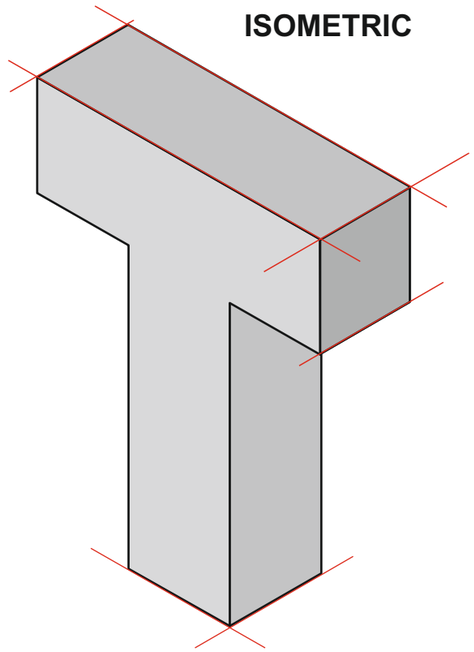

DIMENSIONS
(not drawn to scale)

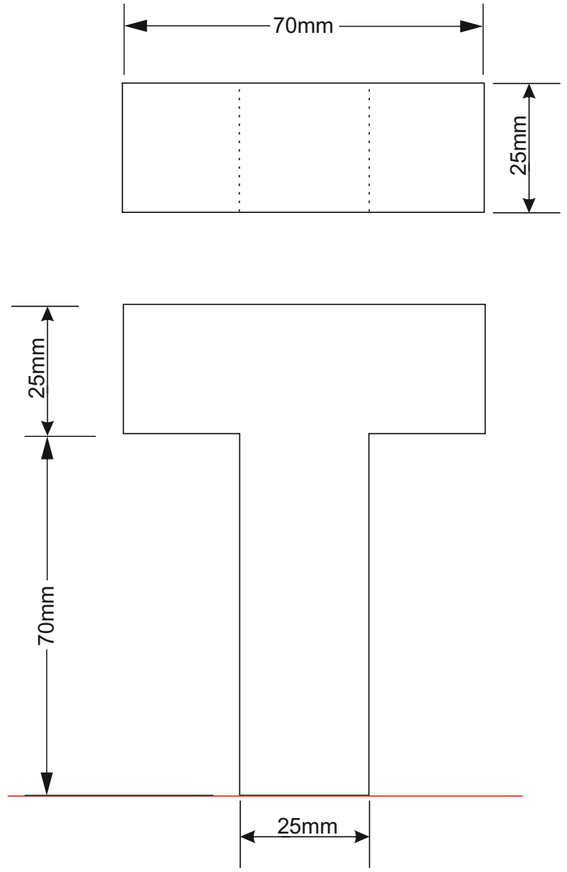