DEVELOPMENTS

EXERCISES

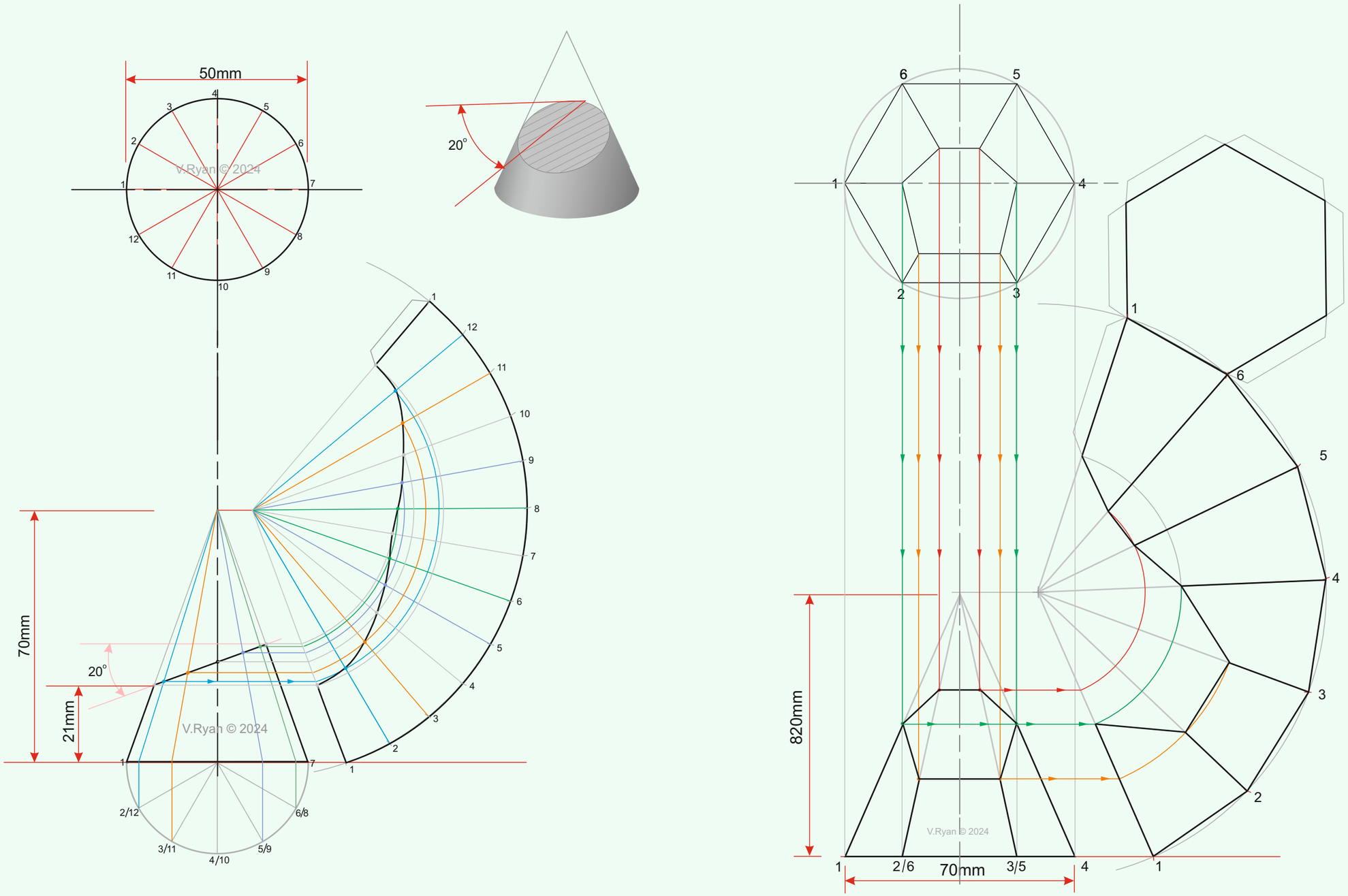

DEVELOPMENTS - SIMPLE CUBOID

HELPFUL LINK: https://technologystudent.com/despro_3/develp1.html

HELPFUL LINK

QUESTION

COMPLETE THE DEVELOPMENT OF THE 'CUBOID PACKAGE' SEEN BELOW. AN ISOMETRIC DRAWING OF THE PACKAGE IS SEEN OPPOSITE.

PLAN VIEW

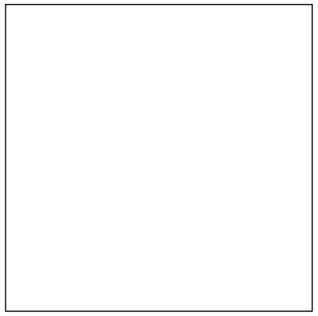

FRONT VIEW

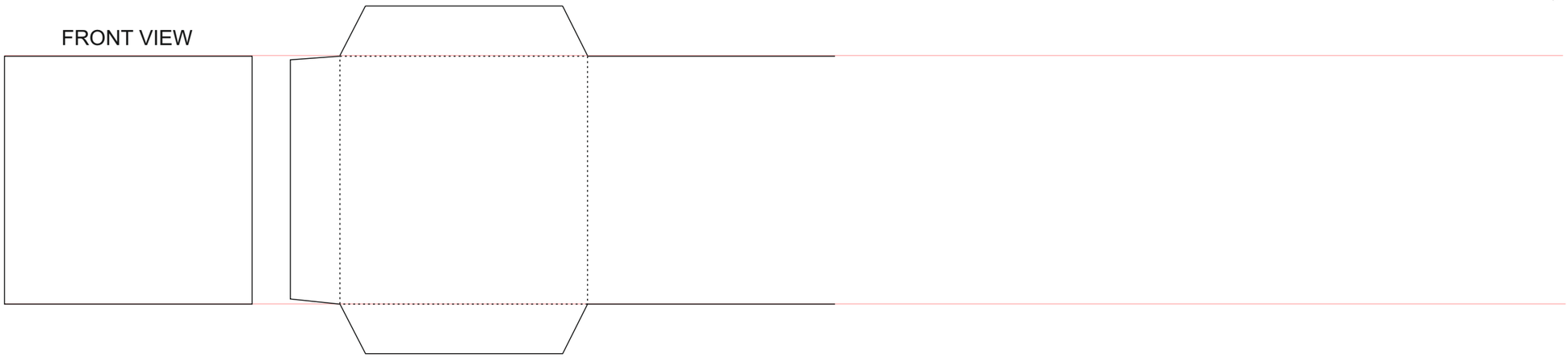

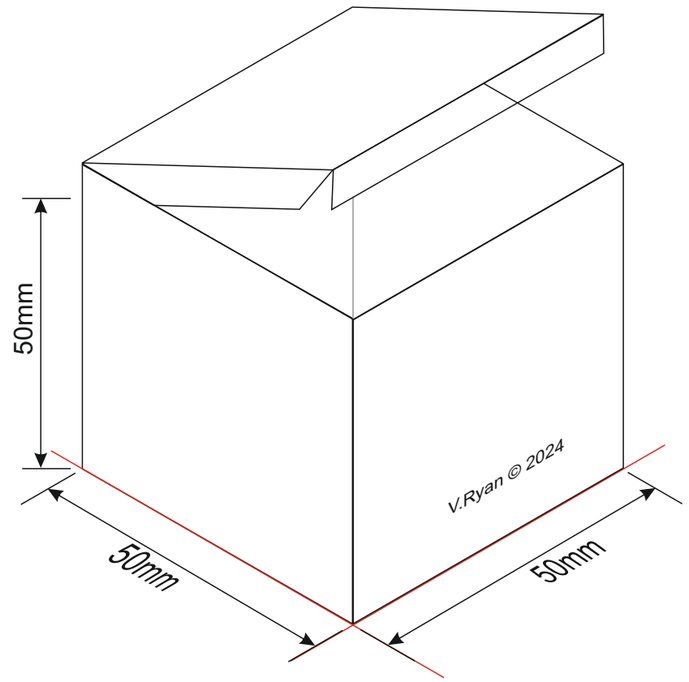

ISOMETRIC DRAWING

DEVELOPMENTS - SIMPLE CYLINDER

WORLD ASSOCIATION OF TECHNOLOGY TEACHERS https://www.facebook.com/groups/254963448192823/ technologystudent.com © 2024 V.Ryan © 2024

HELPFUL LINK: https://technologystudent.com/despro_3/develp2.html

HELPFUL LINK

QUESTION

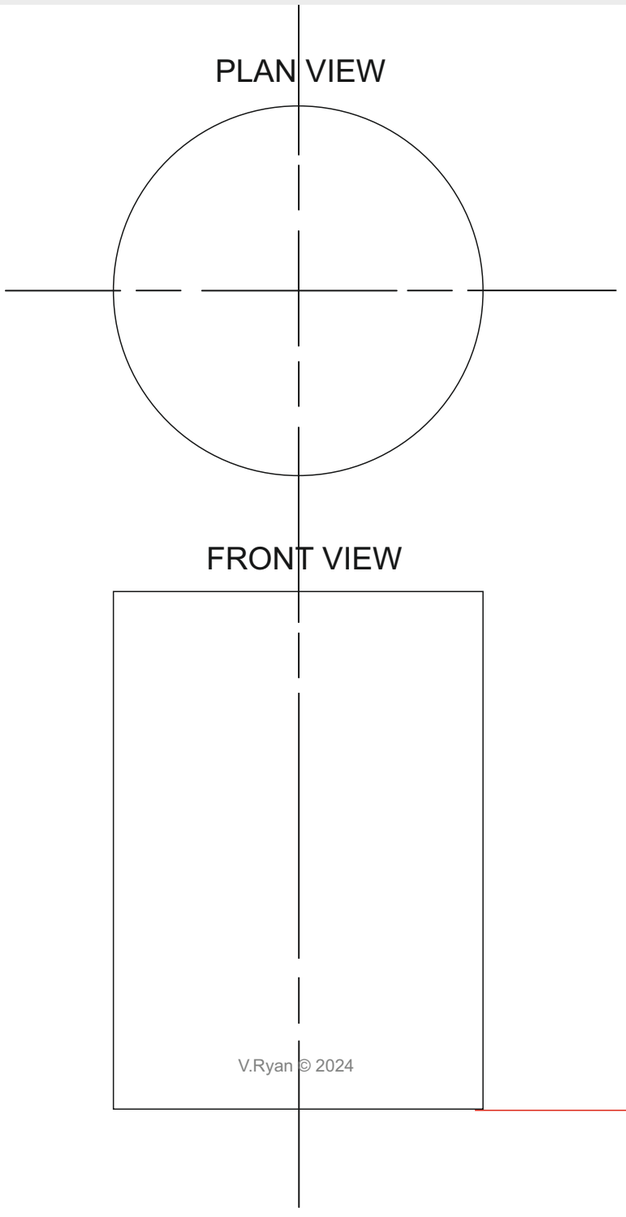

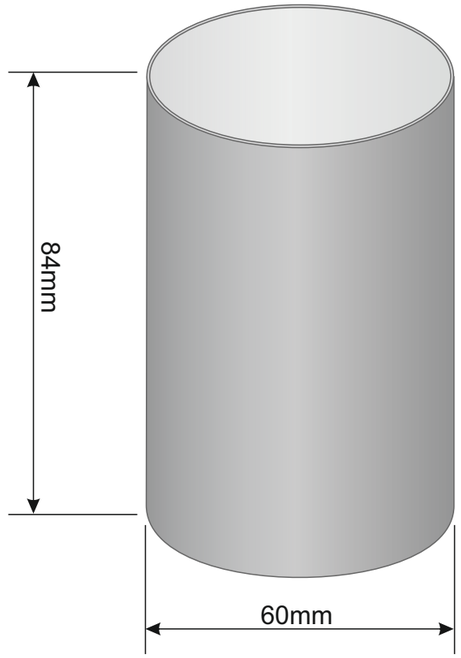

COMPLETE THE DEVELOPMENT OF THE 'CYLINDER' SEEN BELOW. A 3D VERSION OF THE CYLINDRICAL PACKAGE IS SEEN OPPOSITE.

3D VERSION

DEVELOPMENTS - SQUARE PRISM

HELPFUL LINK: https://technologystudent.com/despro_3/develp4.html

HELPFUL LINK

QUESTION

COMPLETE THE DEVELOPMENT OF THE 'OBJECT' SEEN BELOW. A 3D VERSION OF THE OBJECT IS SEEN OPPOSITE.

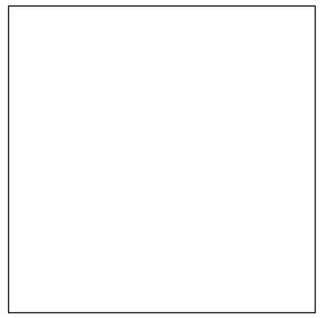

PLAN VIEW

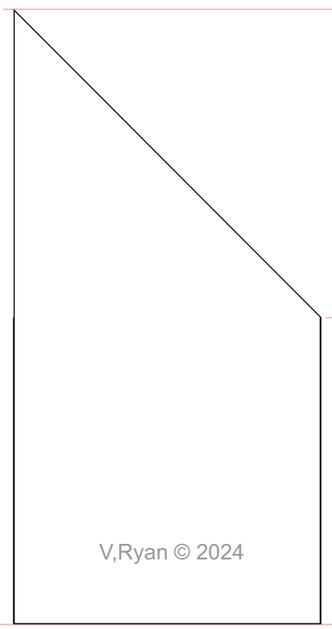

SIDE VIEW

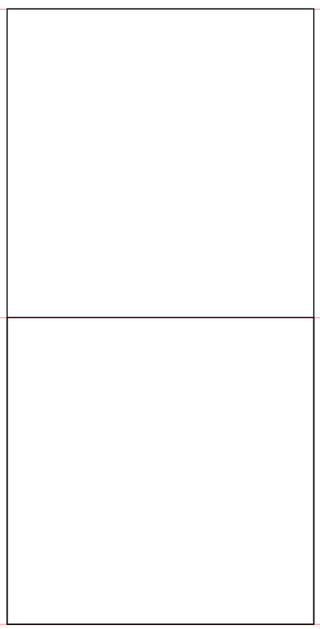

FRONT VIEW

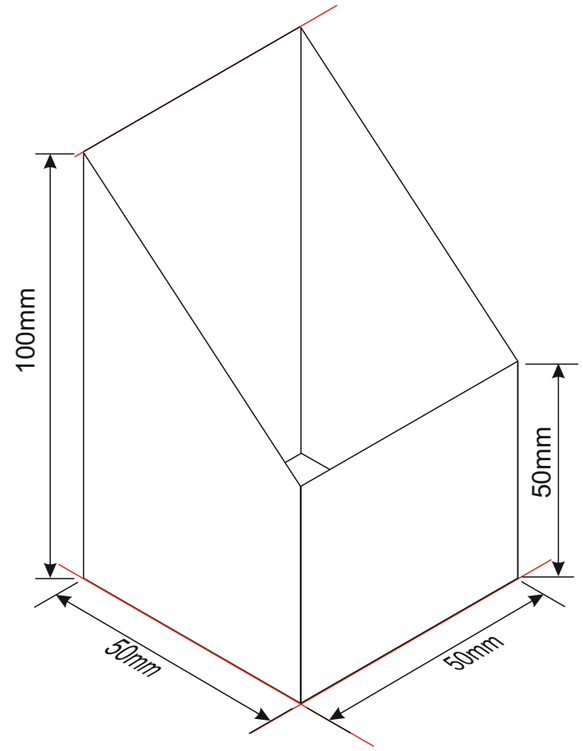

DEVELOPMENTS - TRUNCATED PYRAMID

WORLD ASSOCIATION OF TECHNOLOGY TEACHERS https://www.facebook.com/groups/254963448192823/ technologystudent.com © 2024 V.Ryan © 2024

HELPFUL LINK: https://technologystudent.com/despro_3/develp5.html

HELPFUL LINK

QUESTION

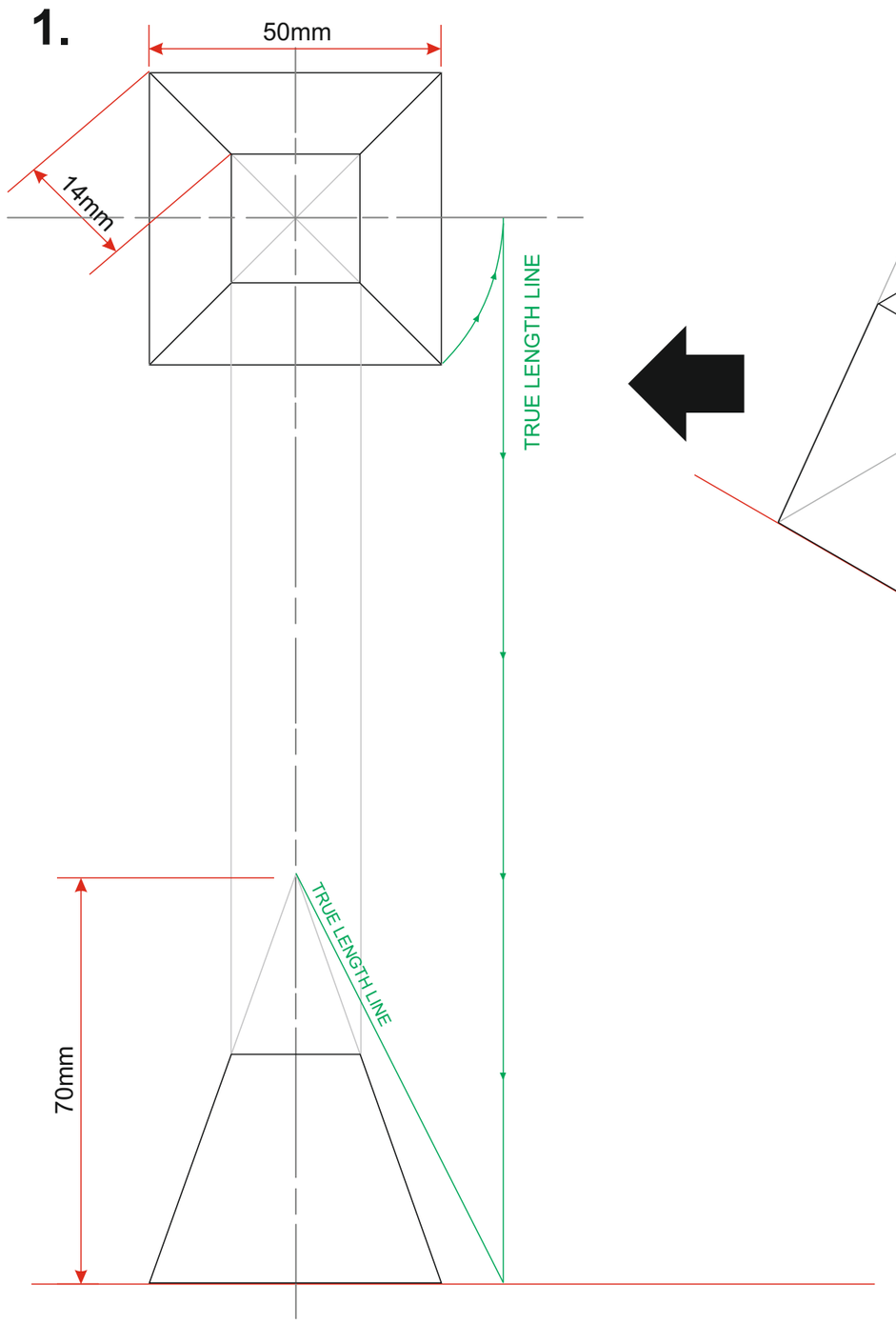

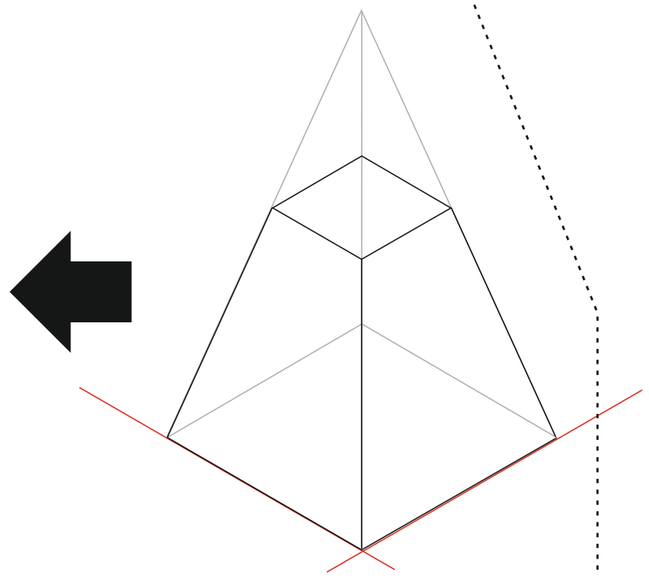

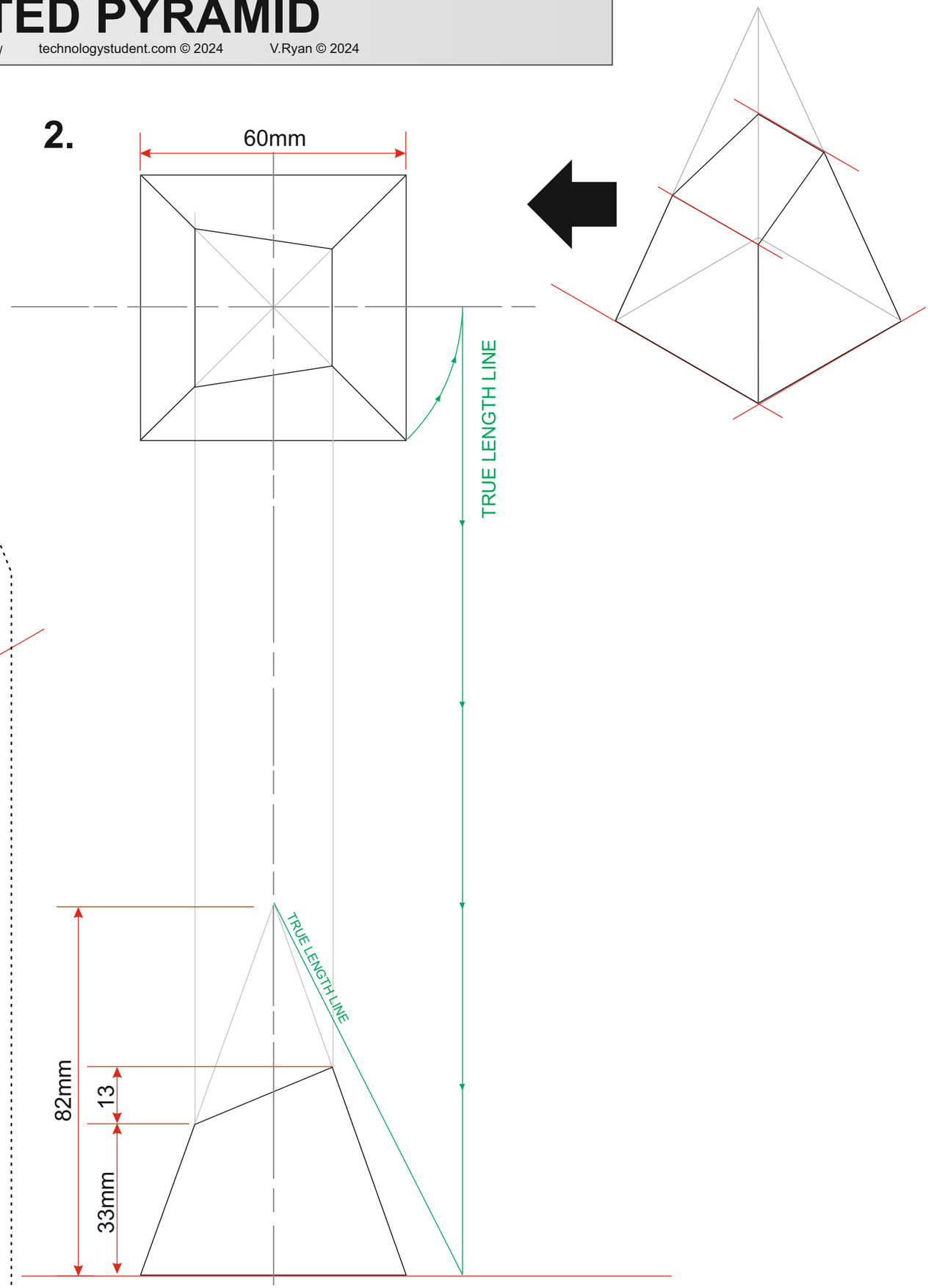

COMPLETE THE DEVELOPMENT OF THE TRUNCATED SQUARE PYRAMIDS 1 AND 2.

DEVELOPMENTS - CONES

QUESTION

COMPLETE THE DEVELOPMENTS OF THE PLAIN AND TRUNCATED CONES.

PLAIN CONE

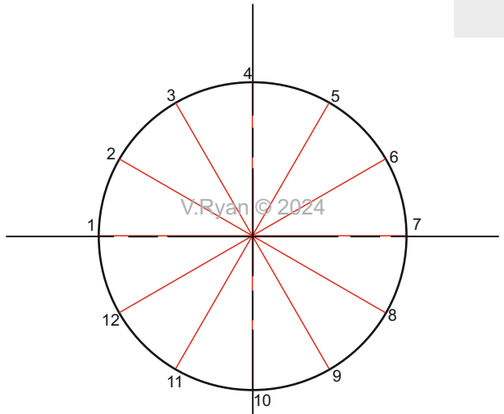

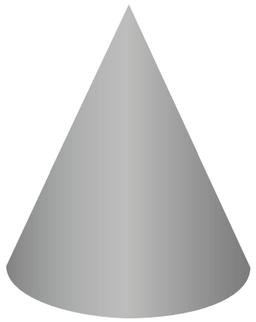

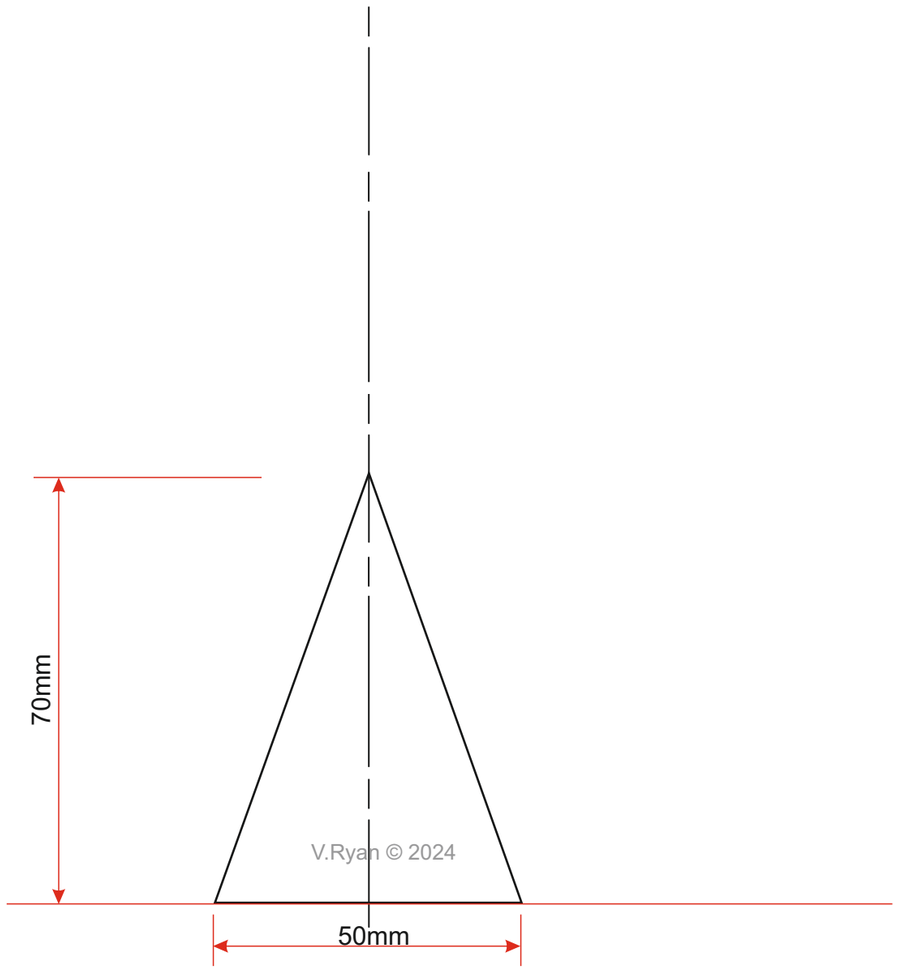

TRUNCATED CONE

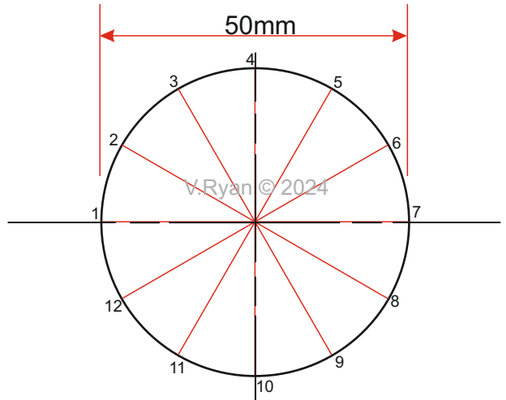

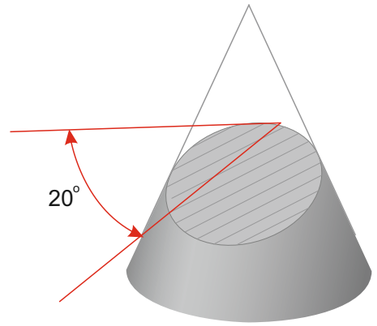

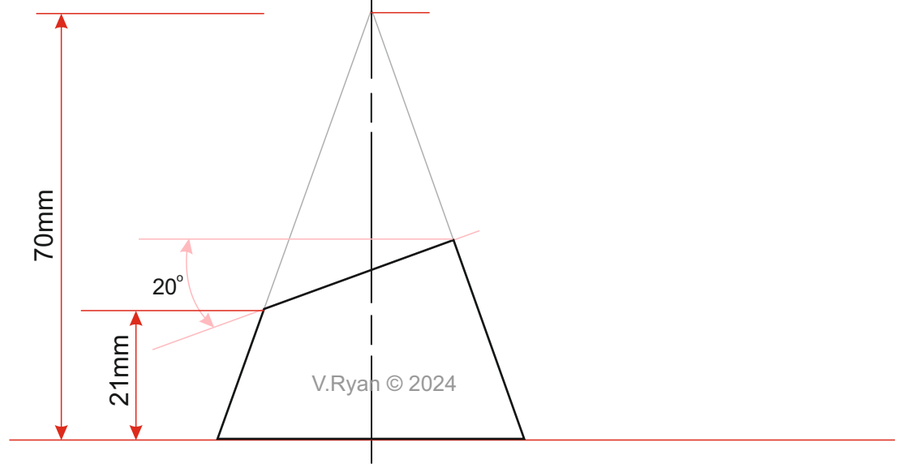

HELPFUL LINK

HELPFUL LINK: https://technologystudent.com/despro_3/develp6.html

DEVELOPMENTS - CURVED SURFACES

QUESTION

HELPFUL LINK

A STRIP OF ALUMINIUM SHEET HAS BEEN CUT TO A TAPERED SHAPE AND FORMED TO A CURVE, AS SHOWN OPPOSITE.

DRAW THE DEVELOPMENT OF THE ALUMINIUM

HELPFUL LINK: https://technologystudent.com/despro_3/develp7.html

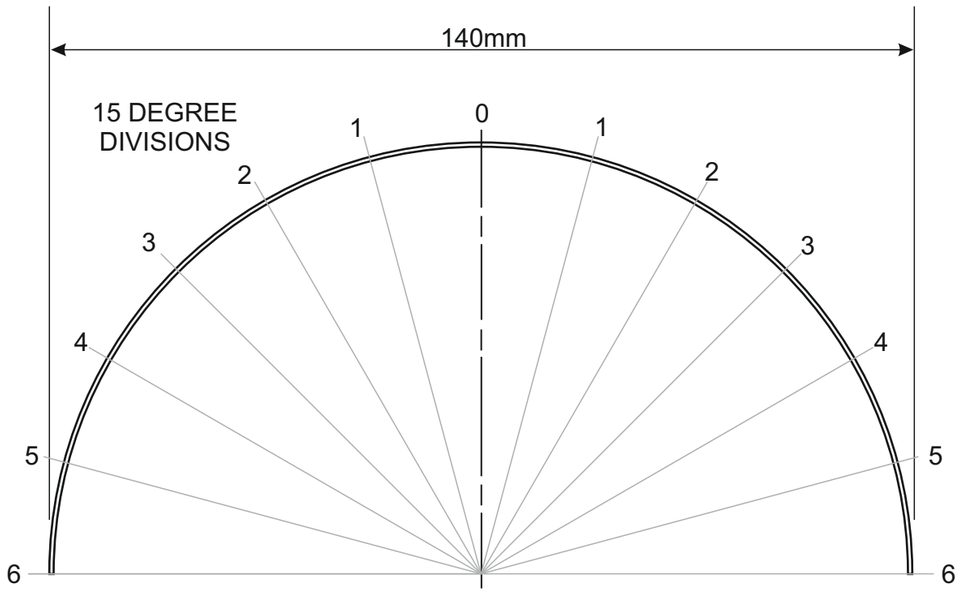

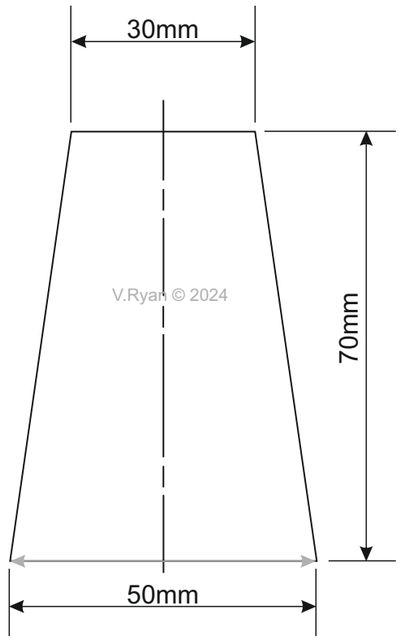

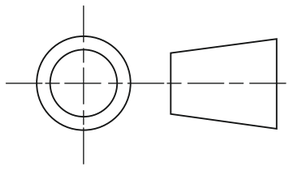

THIRD ANGLE PROJECTION

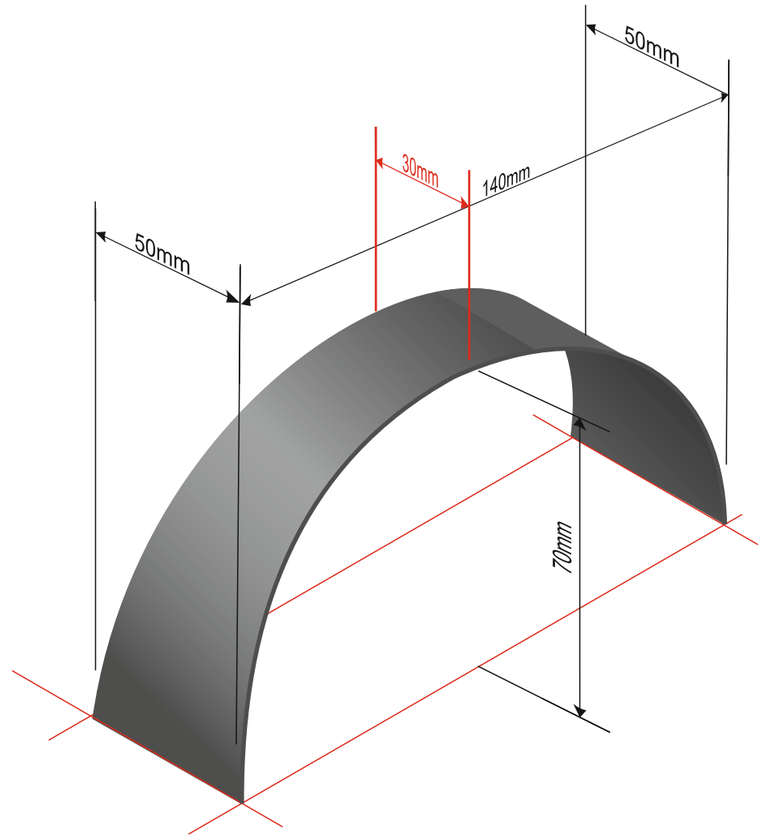

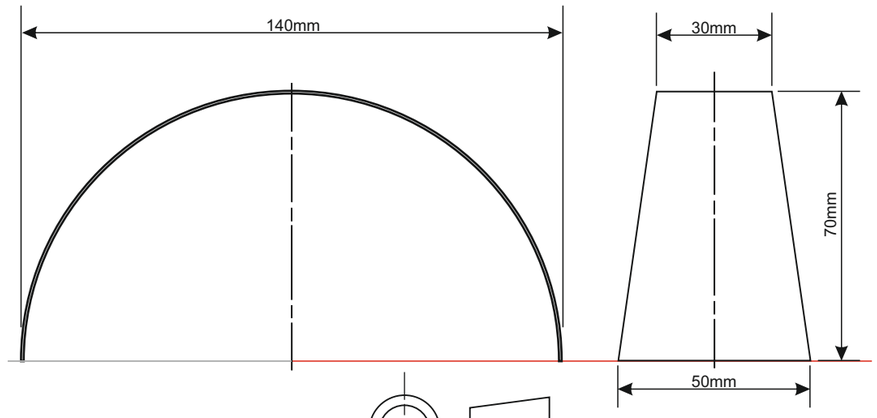

THIRD ANGLE PROJECTION

QUESTION

DEVELOPMENTS - HEXAGONAL PYRAMIDS

WORLD ASSOCIATION OF TECHNOLOGY TEACHERS https://www.facebook.com/groups/254963448192823/ technologystudent.com © 2024 V.Ryan © 2024

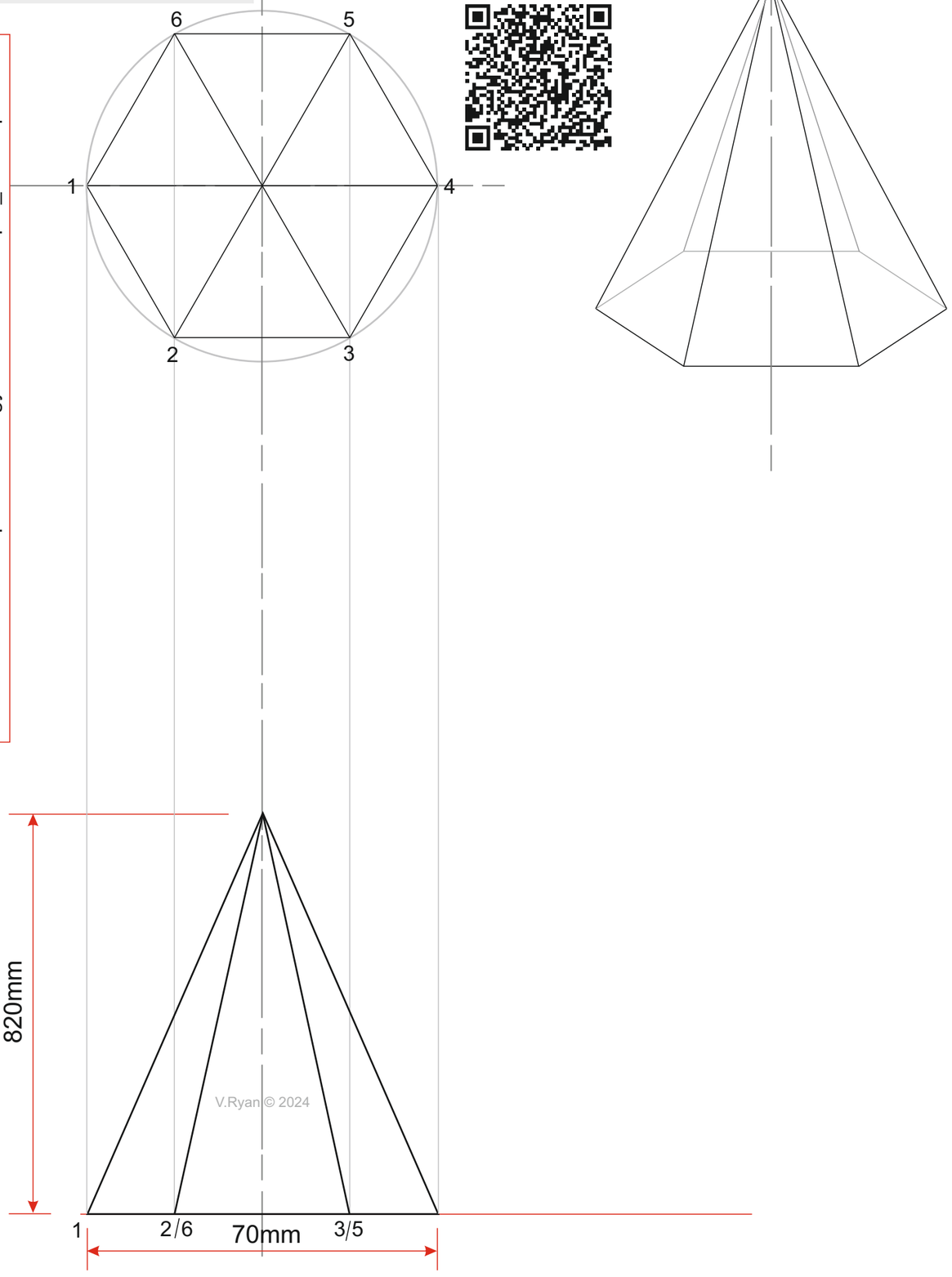

COMPLETE THE DEVELOPMENT OF THE PLAIN PYRAMID

PLAIN HEXAGONAL PYRAMID

HELPFUL LINK

HELPFUL LINK: https://technologystudent.com/despro_3/develp8.html

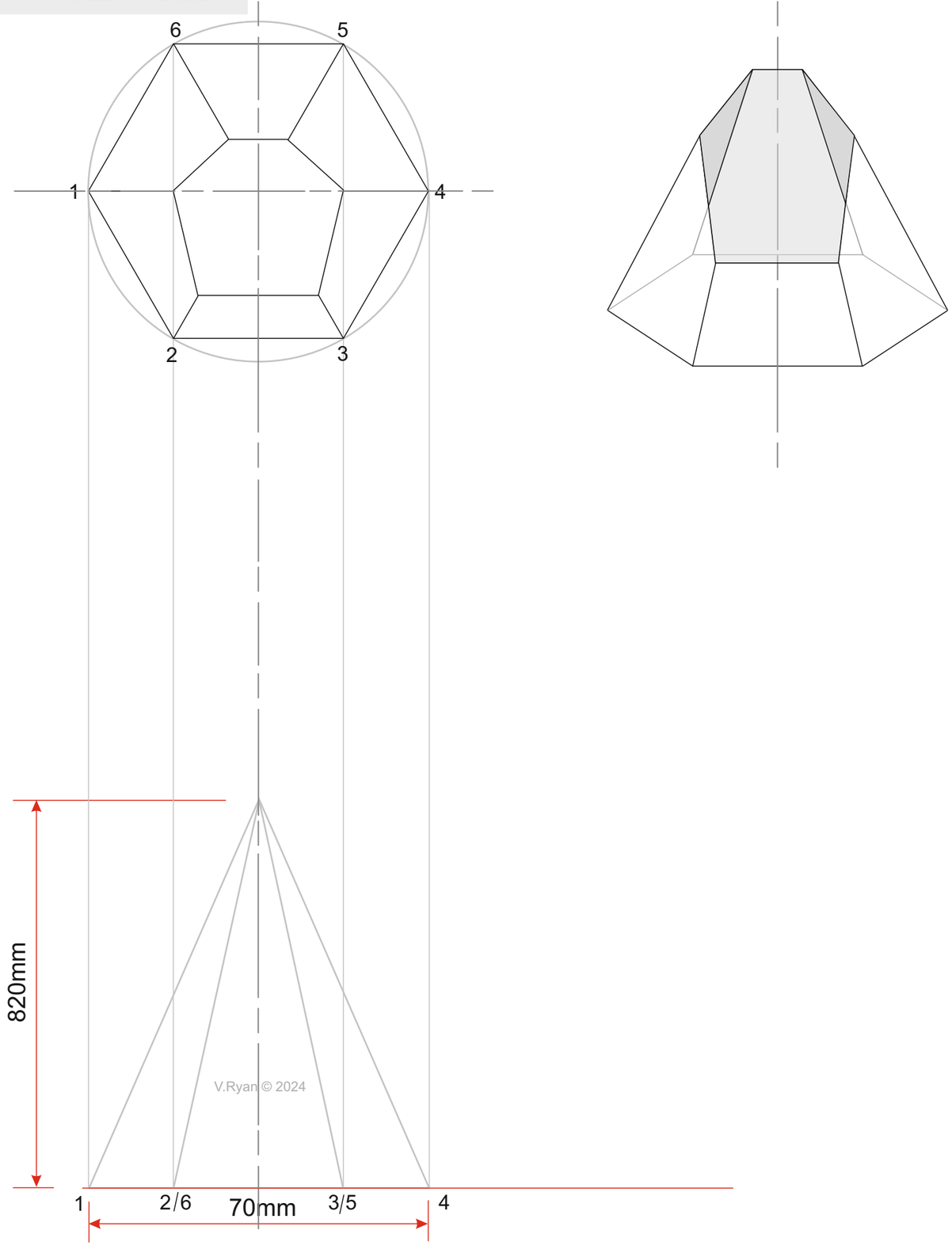

COMPLETE THE DEVELOPMENT OF THE TRUNCATED PYRAMID

TRUNCATED HEXAGONAL PYRAMID

QUESTIONS

DEVELOPMENTS - HEXAGONAL PYRAMIDS

WORLD ASSOCIATION OF TECHNOLOGY TEACHERS https://www.facebook.com/groups/254963448192823/ technologystudent.com © 2024 V.Ryan © 2024

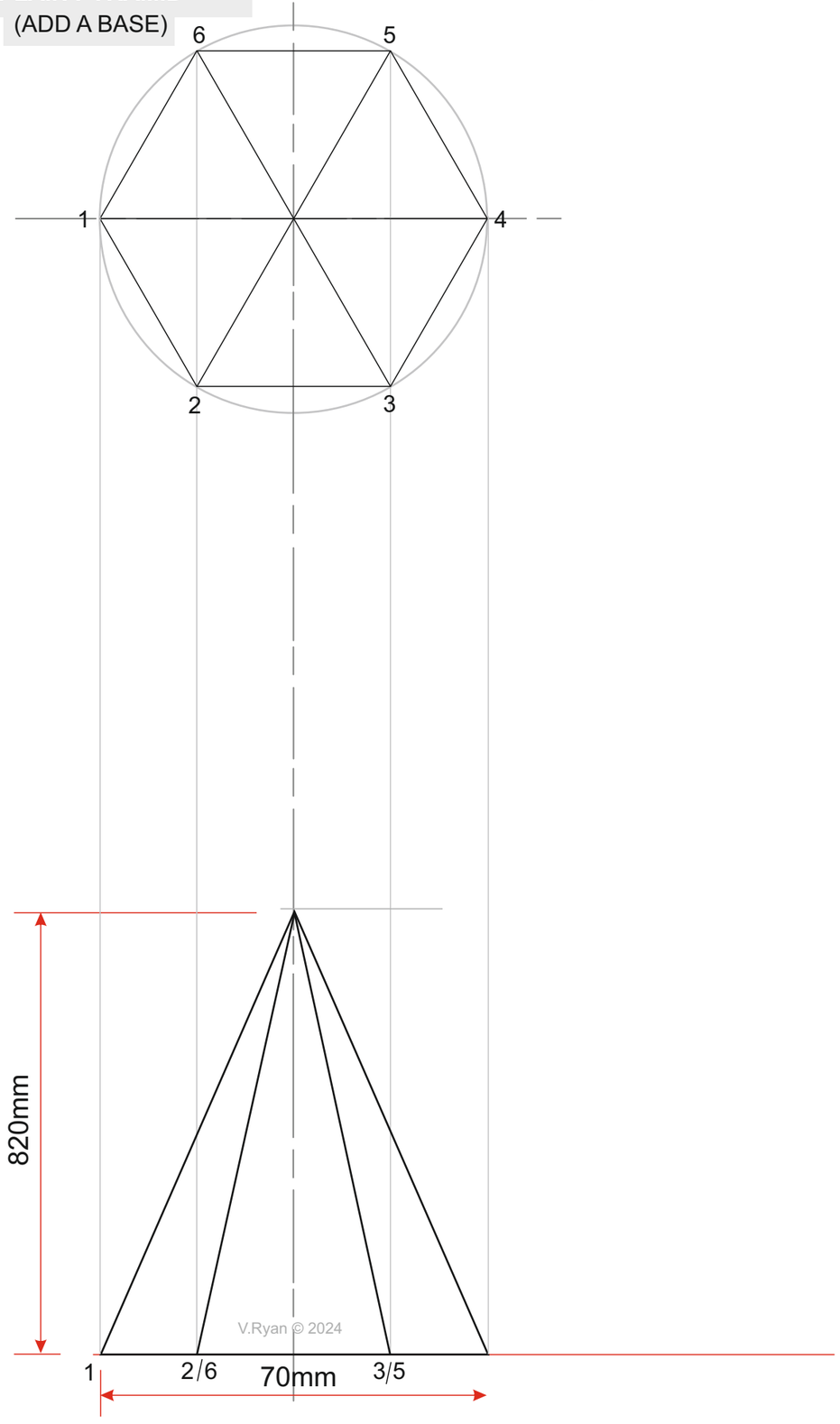

COMPLETE THE DEVELOPMENT OF THE PLAIN PYRAMID
(ADD A BASE)

PLAIN HEXAGONAL PYRAMID WITH BASE

HELPFUL LINK

HELPFUL LINK: https://technologystudent.com/despro_3/develp8.html

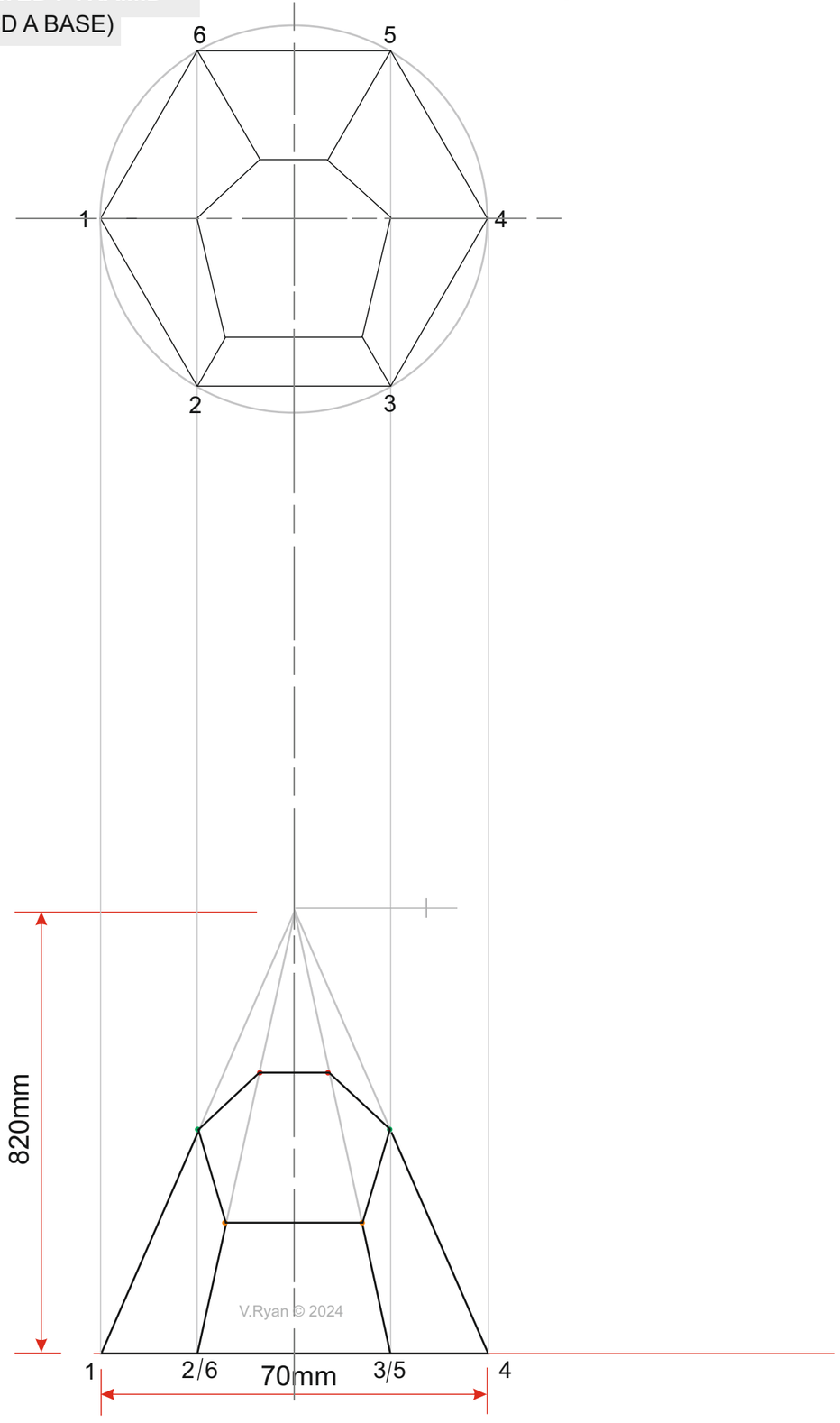

COMPLETE THE DEVELOPMENT OF THE TRUNCATED PYRAMID
(ADD A BASE)

TRUNCATED HEXAGONAL PYRAMID WITH BASE