SKETCHING ISOMETRIC CIRCLES - EXAMINATION QUESTIONS

HELPFUL LINK: https://technologystudent.com/despro_flsh/isocompass2.html

1.

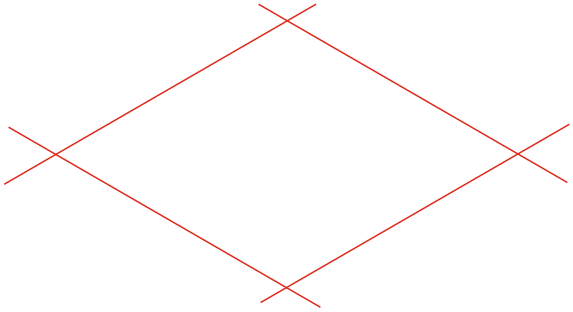

Sketch an isometric circle, using the guidelines shown opposite. ***2 marks***

2.

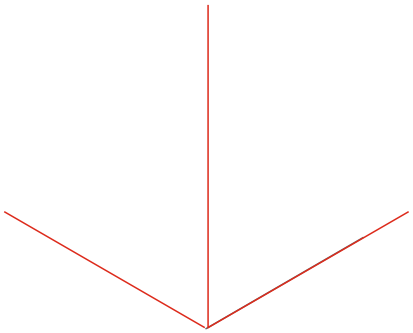

Sketch an isometric cube, using the guidelines shown opposite. Add further guidelines, as you need them. ***2 marks***

3.

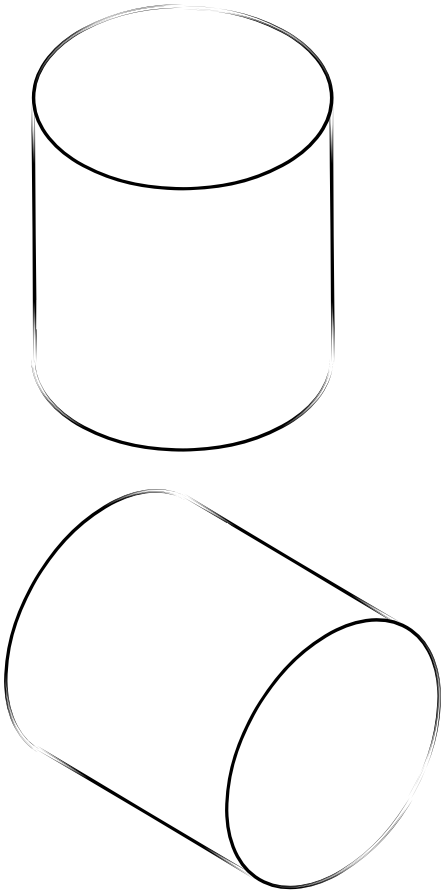

Sketch the two cylinders shown below, in isometric. Do not erase any isometric guidelines you draw, to help complete the question. ***8 Marks***

SKETCHING ISOMETRIC CIRCLES - EXAMINATION QUESTIONS

HELPFUL LINK: https://technologystudent.com/despro_flsh/isocompass2.html

4.

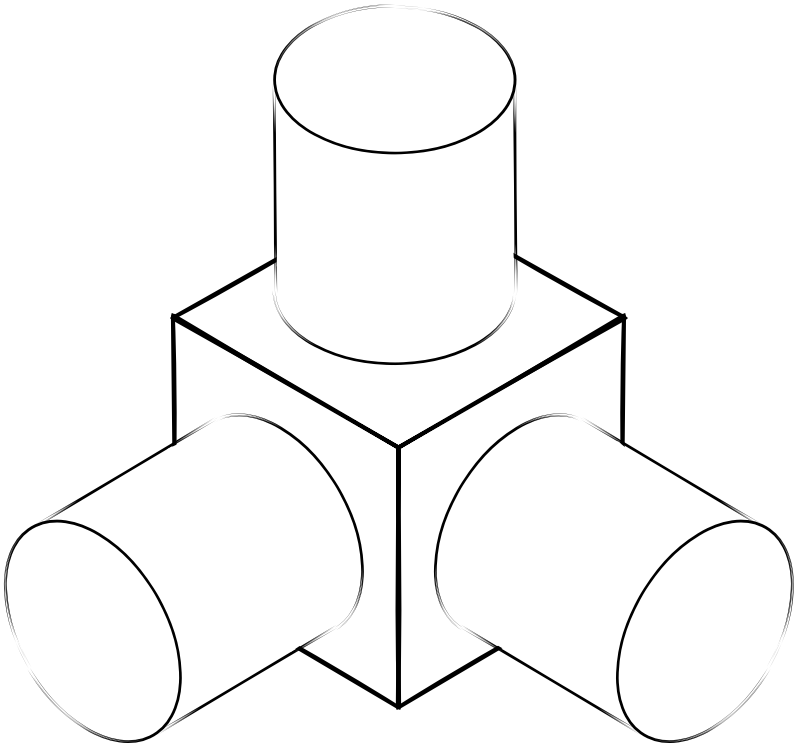

Accurately sketch the object shown opposite, in isometric. Do not erase any isometric guidelines you draw, to help complete the question.
10 Marks