SCREEN PRINTING

V.Ryan © 2000 - 2008

On behalf of The World Association of Technology Teachers

W.A.T.T.

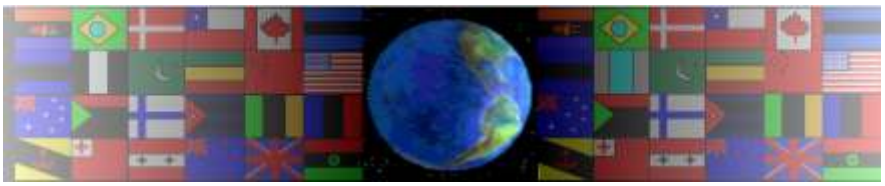

World Association of Technology Teachers

The 'Perspective Exercise' can be printed and used by teachers and students. It is recommended that you view the website www.technologystudent.com before attempting the design sheet .

THESE MATERIALS CAN BE PRINTED AND USED BY TEACHERS AND STUDENTS.
THEY MUST NOT BE EDITED IN ANY WAY OR PLACED ON ANY OTHER MEDIA INCLUDING WEB SITES AND INTRANETS.
NOT FOR COMMERCIAL USE.
THIS WORK IS PROTECTED BY COPYRIGHT LAW.
IT IS ILLEGAL TO DISPLAY THIS WORK ON ANY WEBSITE/MEDIA STORAGE OTHER THAN www.technologystudent.com

SCREEN PRINTING

V.Ryan © 2008 World Association of Technology Teachers

1.

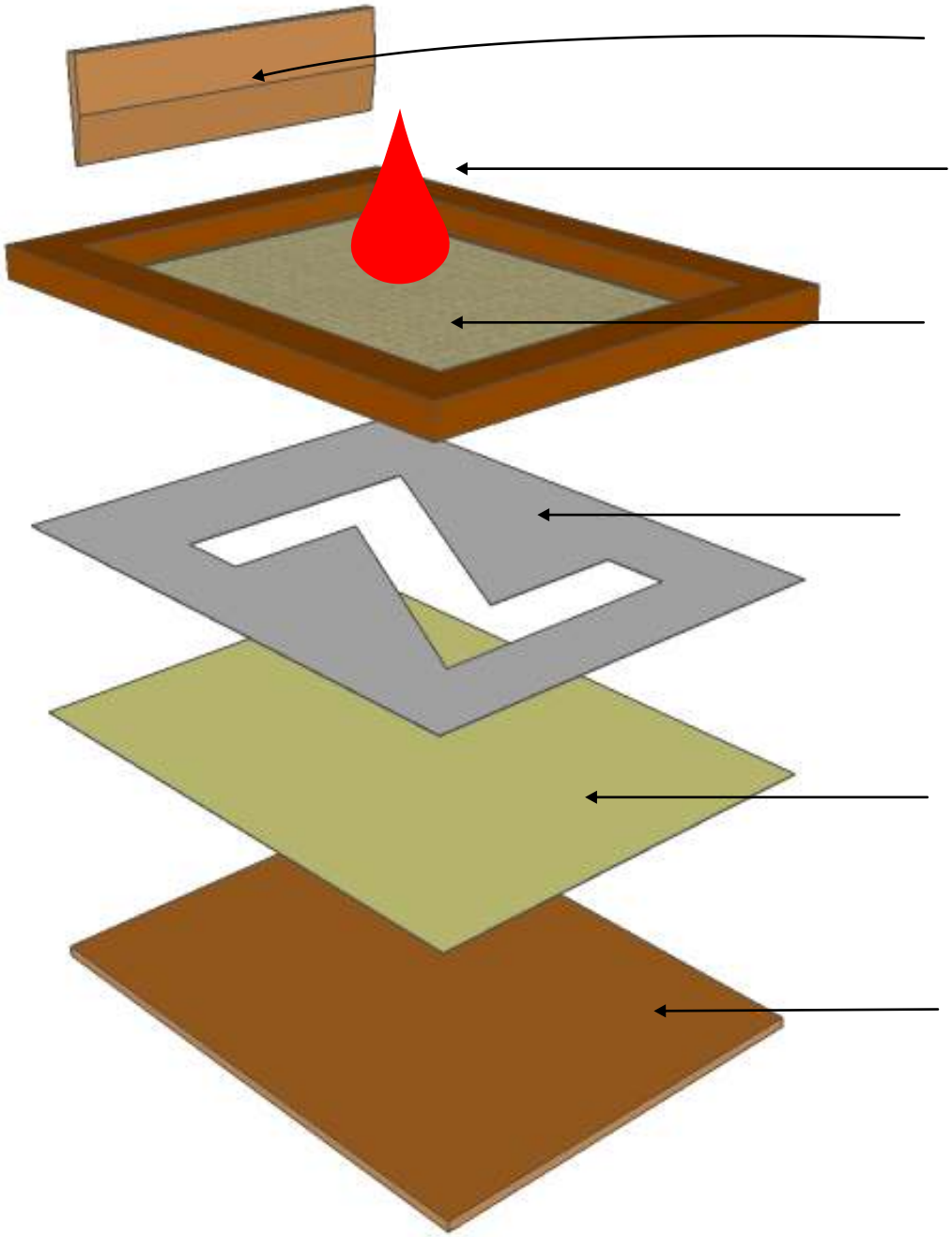

A diagram representing the process known as screen printing is seen below. The names of the various parts are also listed. Add the names to the diagram, indicating the various parts.

BLADE TEMPLATE PAPER BASE INK SCREEN

2. Explain the functions of the following parts, when screen printing.

INK: _____

_____

TEMPLATE: _____

_____

BLADE: _____

_____

V.Ryan © 2008 World Association of Technology Teachers

3.

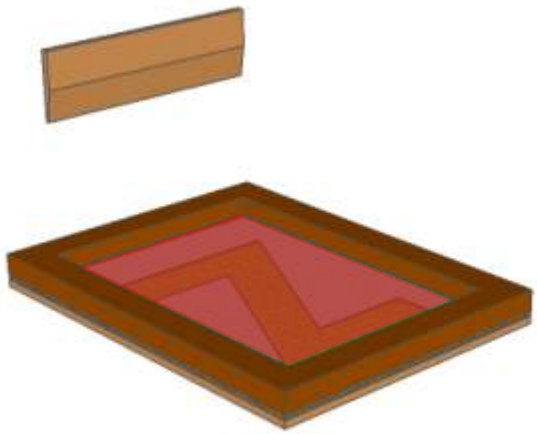

The diagram below shows one stage of screen printing. Write a description / explanation alongside the diagram.

4. Draw four sketches that represent stages of the screen printing process. Add a simple label under each stage (number one has been completed for you).

1.

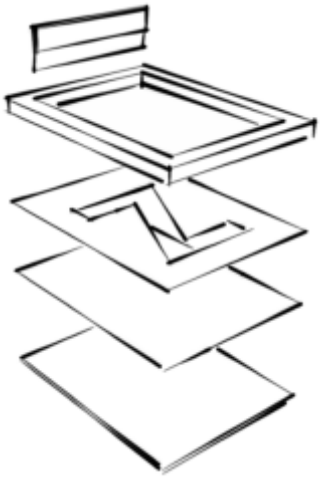

ALL THE SCREEN PRINTING EQUIPMENT

IS MADE READY

2.

3.

4.