ISOMETRIC SKETCHING AND RENDERING EXERCISES

V.Ryan © 2000 - 2017

On behalf of The World Association of Technology Teachers

W.A.T.T.

World Association of Technology Teachers

This exercise can be printed and used by teachers and students. It is recommended that you view the website (www.technologystudent.com) before attempting the design sheet .

THESE MATERIALS CAN BE PRINTED AND USED BY TEACHERS AND STUDENTS.
THEY MUST NOT BE EDITED IN ANY WAY OR PLACED ON ANY OTHER MEDIA INCLUDING WEB SITES AND INTRANETS.
NOT FOR COMMERCIAL USE.
THIS WORK IS PROTECTED BY COPYRIGHT LAW.
IT IS ILLEGAL TO DISPLAY THIS WORK ON ANY WEBSITE/MEDIA STORAGE OTHER THAN www.technologystudent.com

ISOMETRIC DRAWING - MOBILE PHONE - ISOMETRIC SKETCH

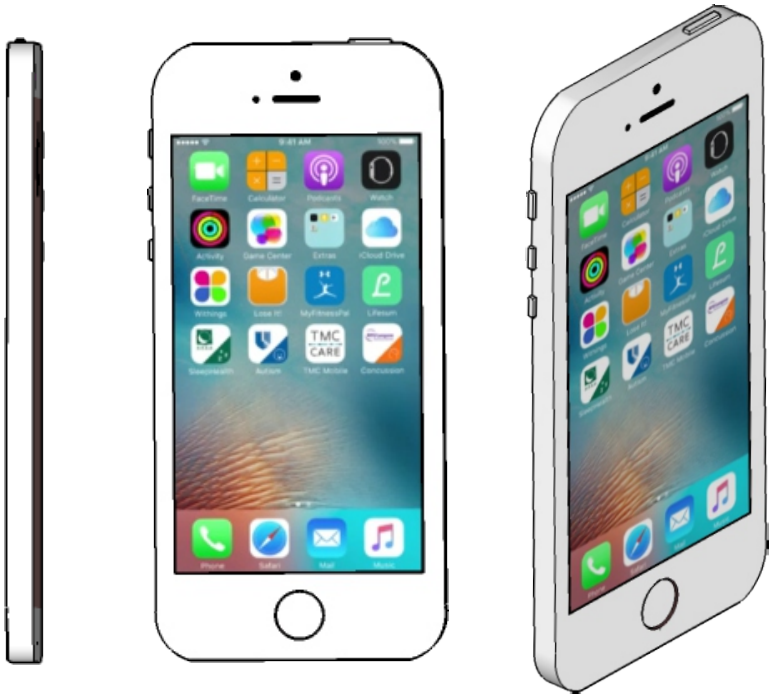

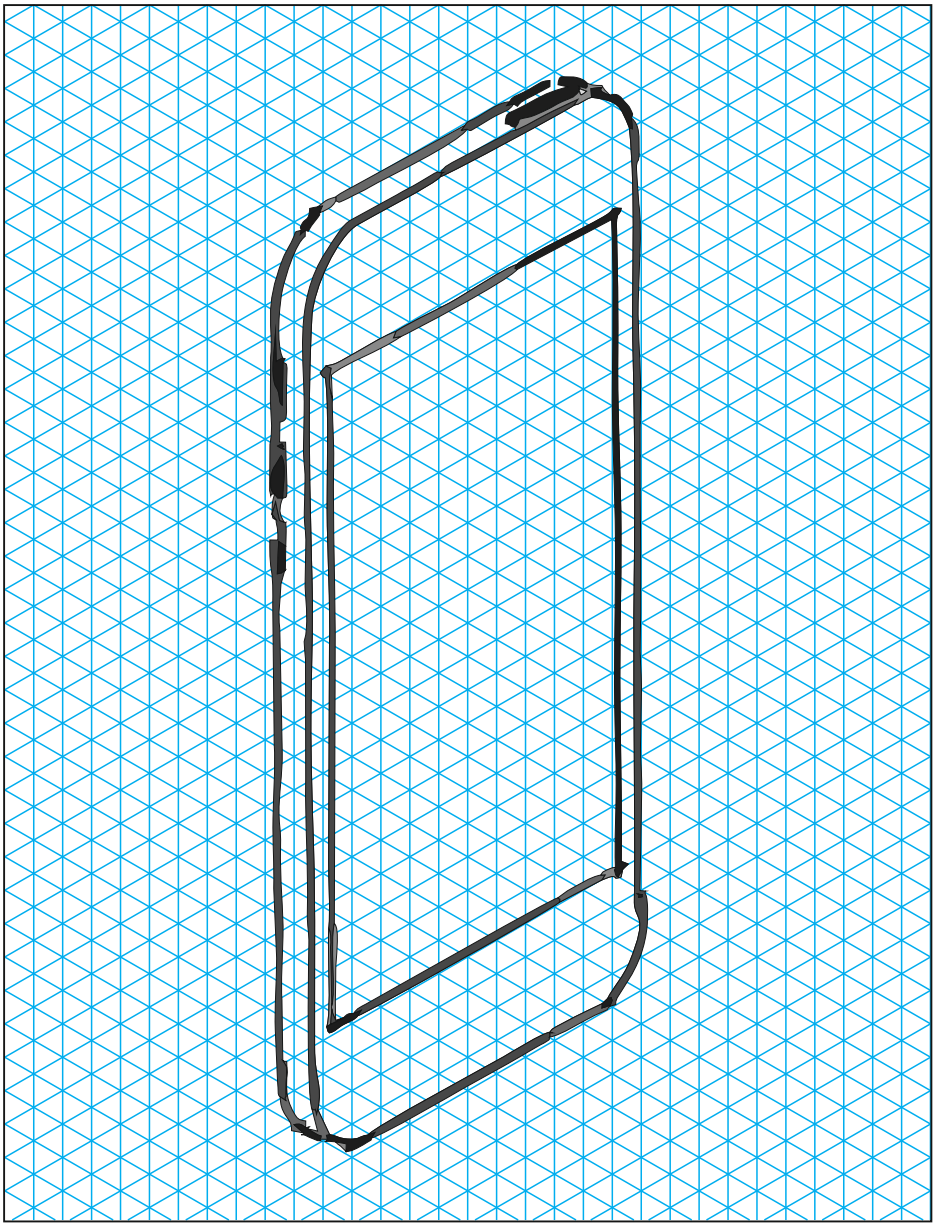

Study the three views of the mobile phone seen opposite. Using the isometric grid at the bottom of the page, sketch an accurate 3D outline version.

ISOMETRIC DRAWING - MOBILE PHONE - ISOMETRIC SKETCH

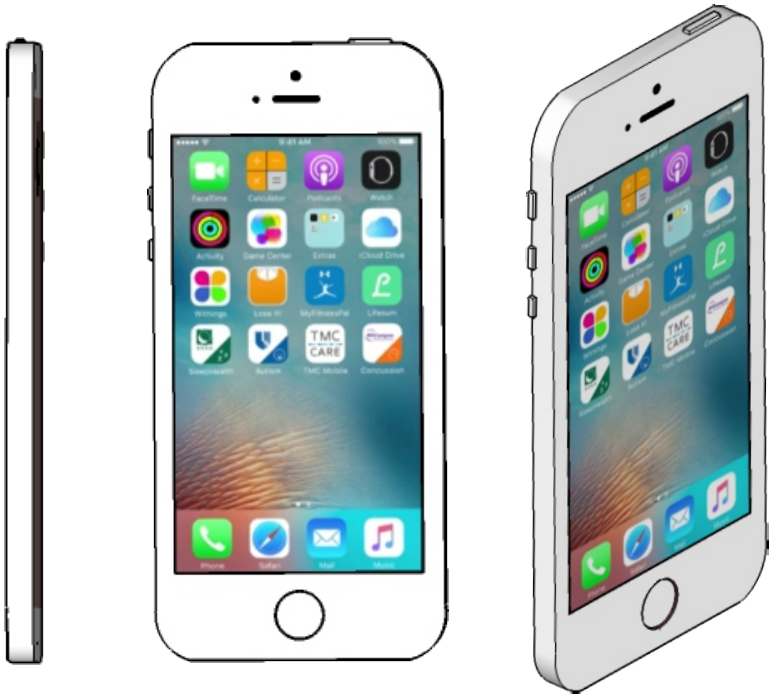

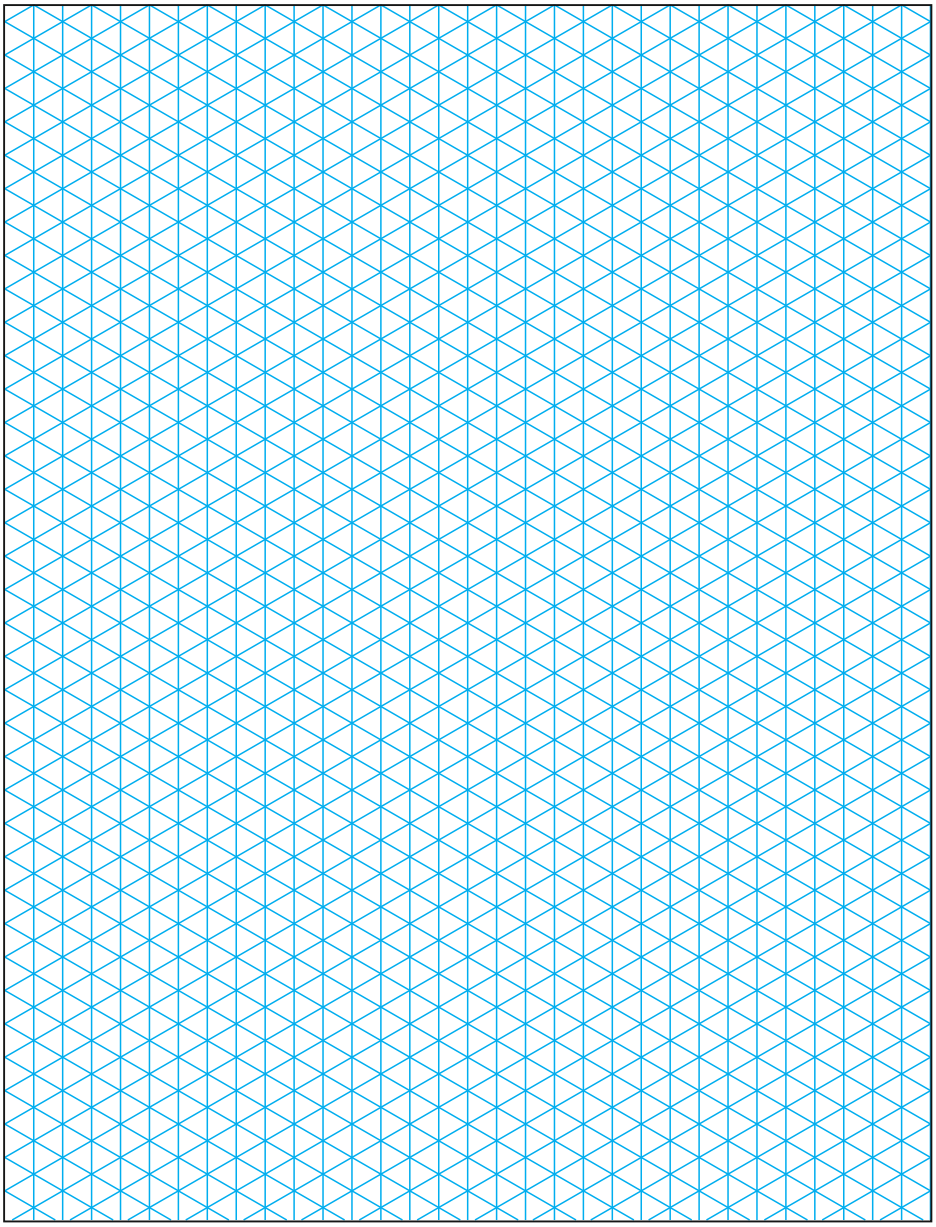

Study the three views of the mobile phone seen opposite. Using the isometric grid at the bottom of the page, sketch an accurate 3D outline version.

ISOMETRIC DRAWING - MOBILE PHONE - ISOMETRIC SKETCH

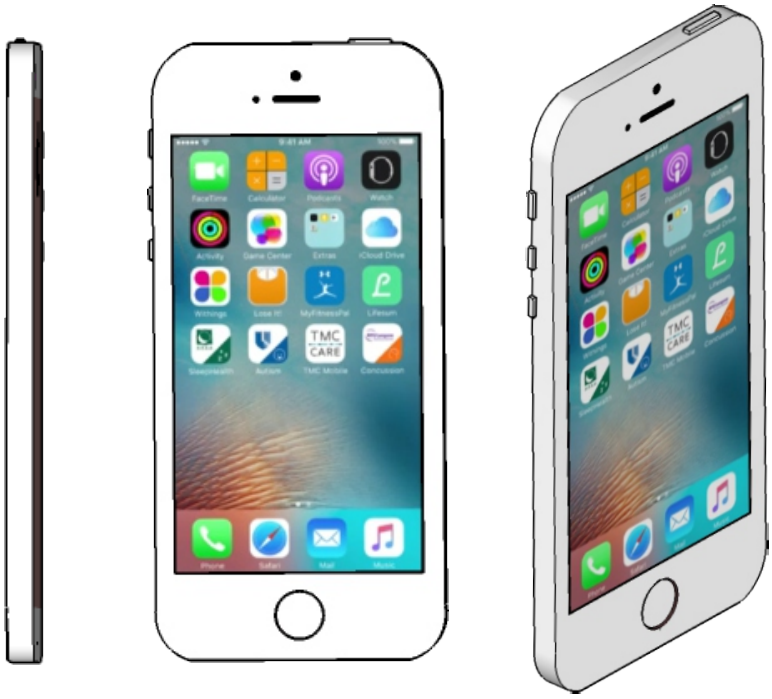

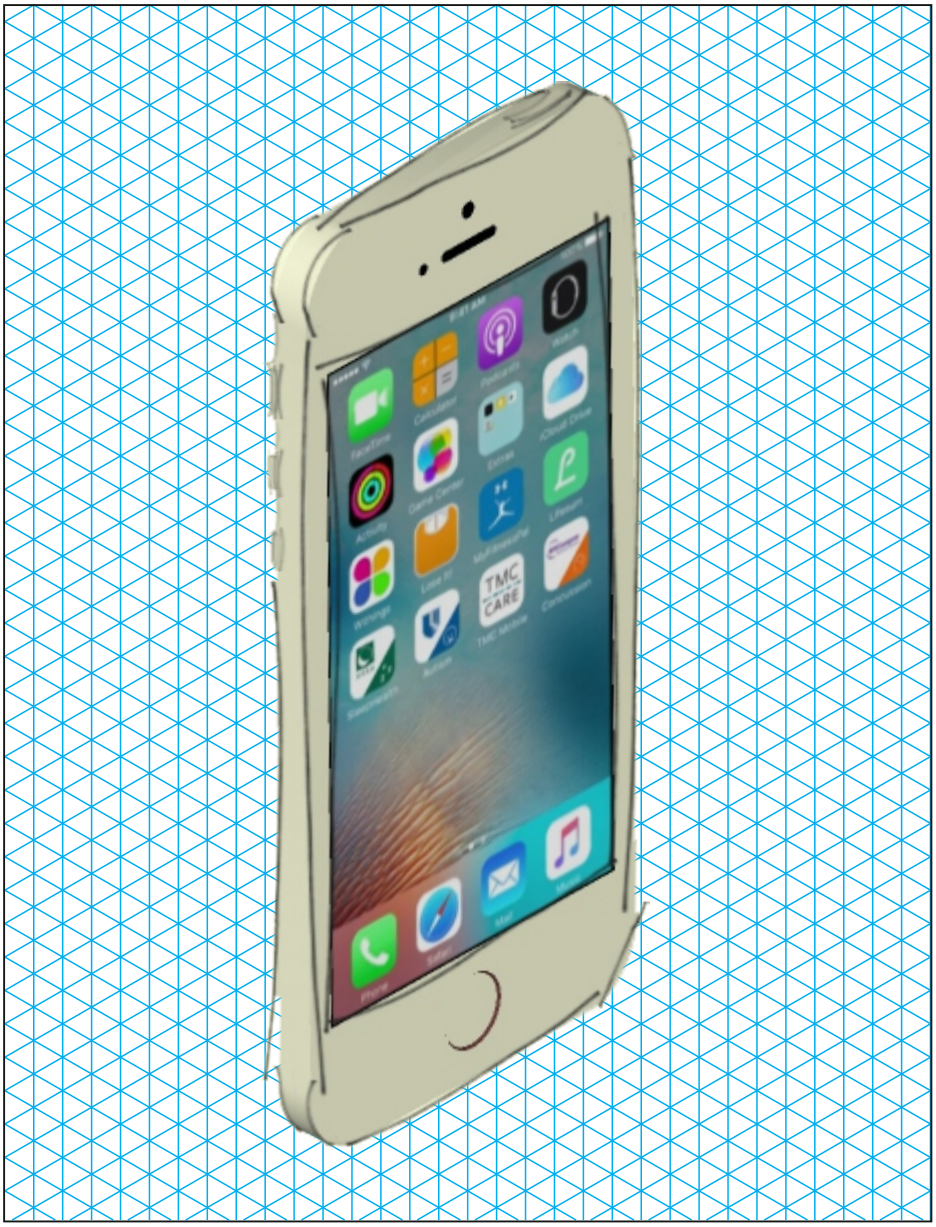

Study the three views of the mobile phone seen opposite. Using the isometric grid at the bottom of the page, sketch an accurate 3D version.

Add realistic colour and detail.

ISOMETRIC DRAWING - MOBILE PHONE - ISOMETRIC SKETCH

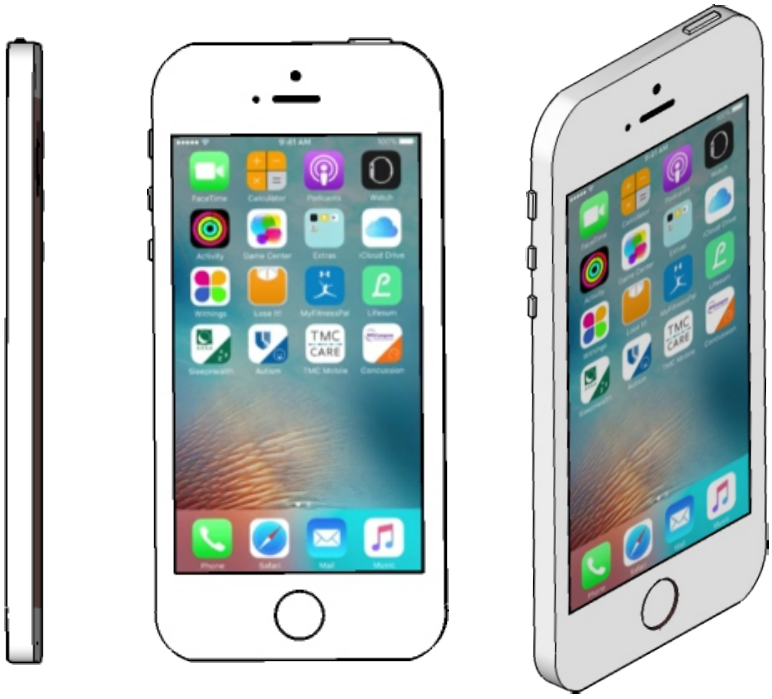

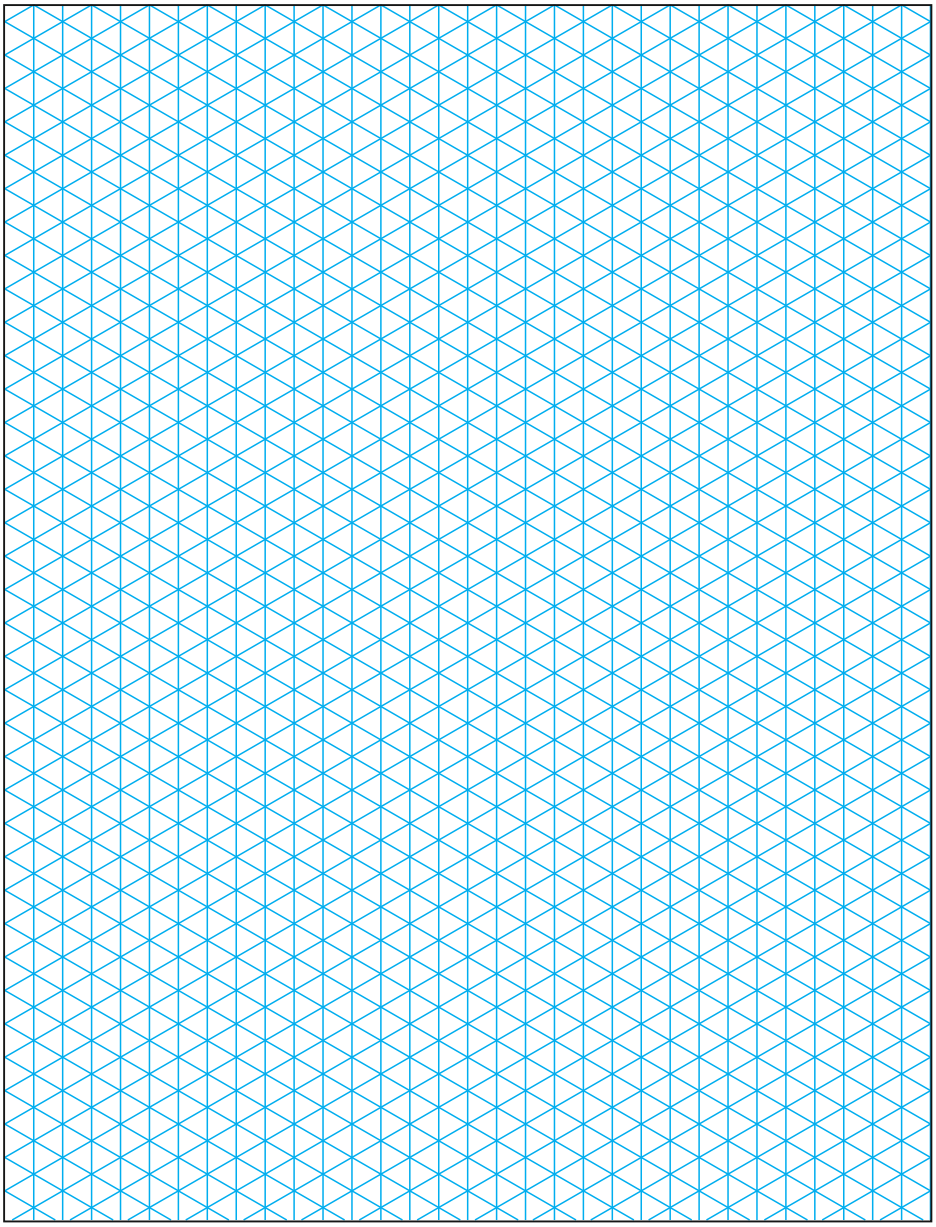

Study the three views of the mobile phone seen opposite. Using the isometric grid at the bottom of the page, sketch an accurate 3D version.

Add realistic colour and detail.