DRAWING ISOMETRIC CIRCLES - EXAMINATION QUESTIONS

HELPFUL LINK: https://technologystudent.com/despro_flsh/isocompass1.html

1.

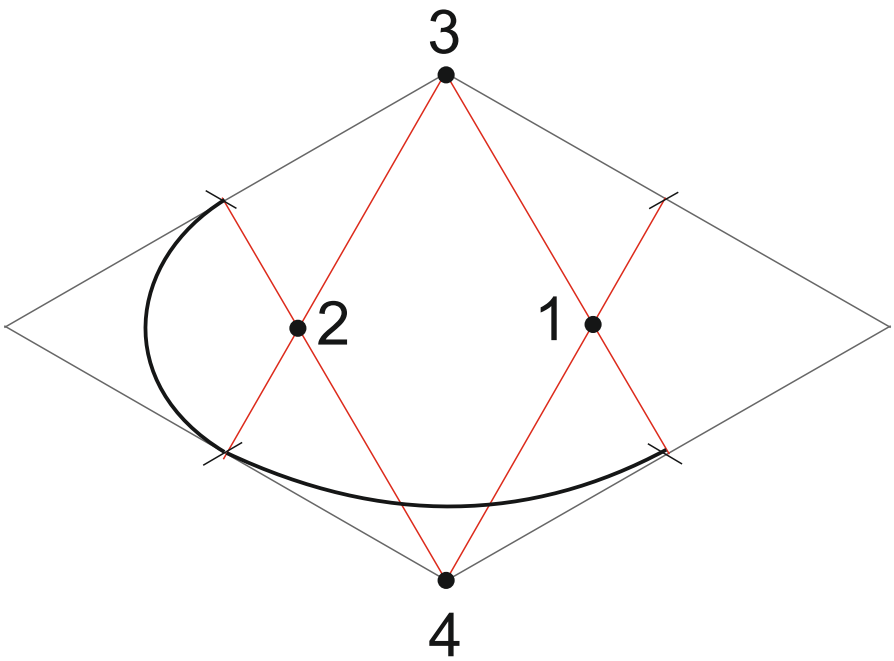

Using the compass technique, complete the isometric circle. ***2 marks***

2. Draw isometric circles in the squares, using the compass technique. Do not erase any isometric guidelines you draw, to help you complete the question. ***8 marks***

SAMPLE

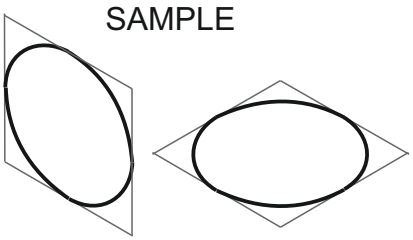

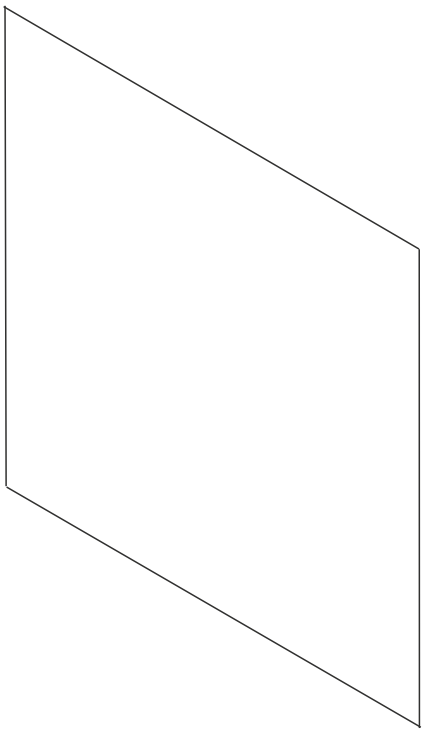

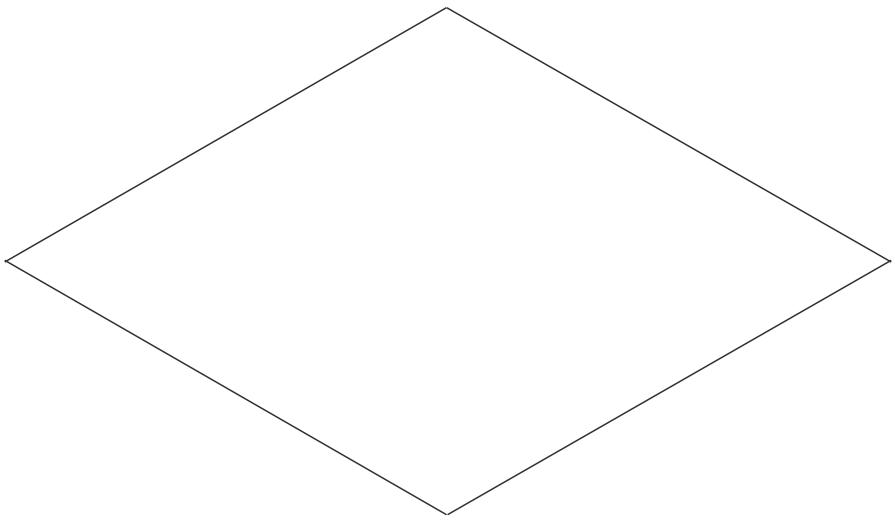

DRAWING ISOMETRIC CIRCLES - EXAMINATION QUESTIONS

HELPFUL LINK: https://technologystudent.com/despro_flsh/isocompass1.html

3.

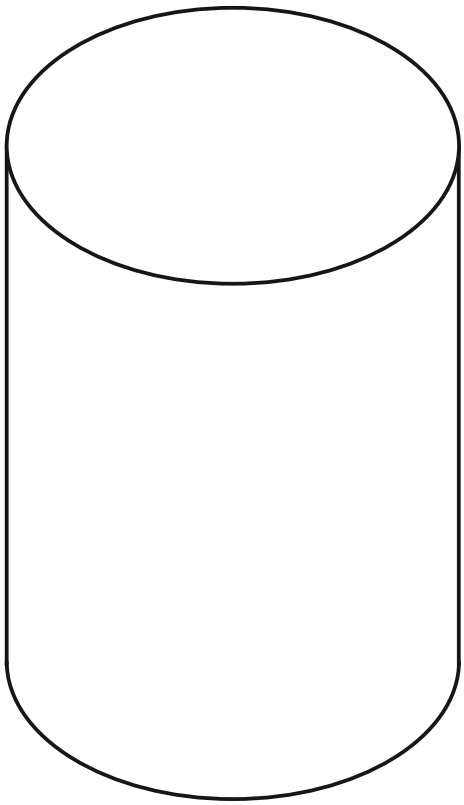

Below is a cylinder drawn in isometric. Draw an exact copy alongside the original. Use the compass method, when drawing the isometric circles. Do not erase any isometric guidelines you draw, to help you complete the question. ***8 marks***

4. Draw an isometric cylinder, using the two isometric squares as the 'ends'. ***8 marks***

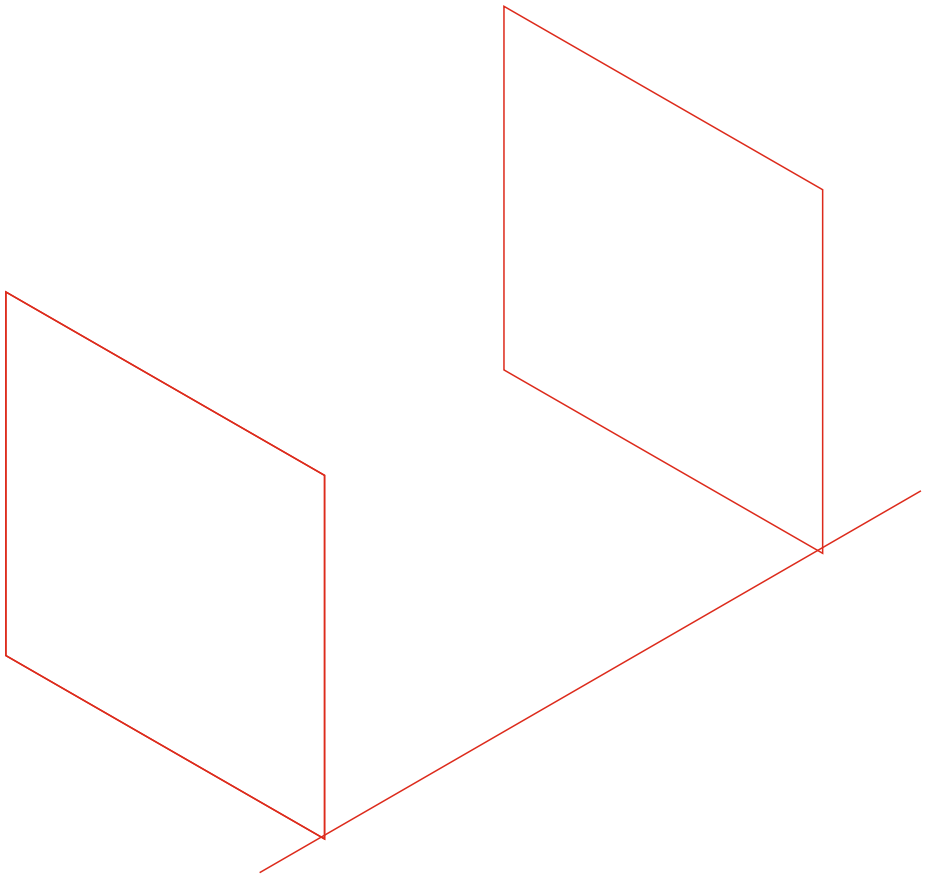

SAMPLE

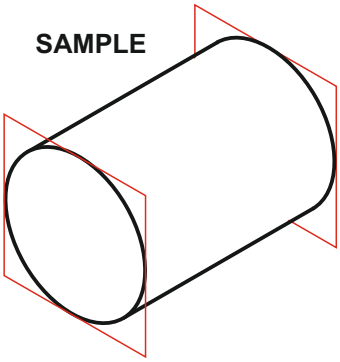