THE HACKSAW AND JUNIOR HACKSAW

WORLD ASSOCIATION OF TECHNOLOGY TEACHERS https://www.facebook.com/groups/254963448192823/ www.technologystudent.com © 2021 V.Ryan © 2021

CLICK ON THE SMALL CIRCLES FOR LINKS TO USEFUL INFORMATION.

1. What type of materials are cut to size / shape using a hacksaw?

2. Why are hacksaws adjustable (sometimes hacksaws are referred to as adjustable hacksaws)? Name the two standard sizes of blade.

HACKSAW

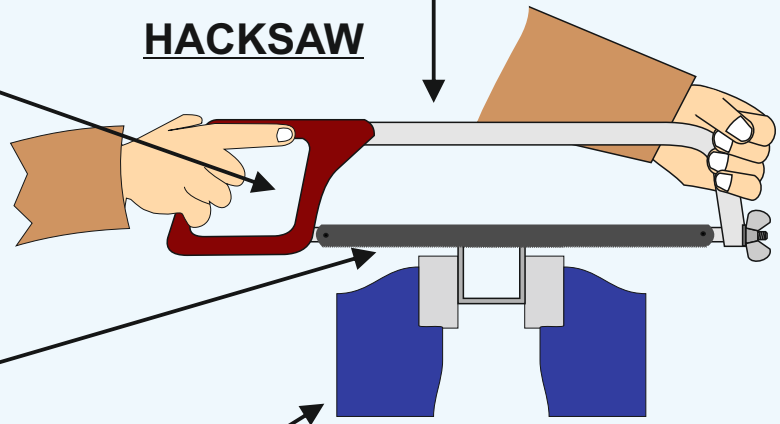

3.

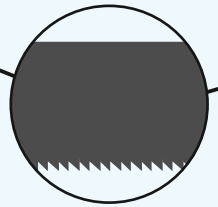

What is the meaning of TPI? Include a diagram / sketch to support your answer.

4. Draw a labelled diagram of a hacksaw.

5.

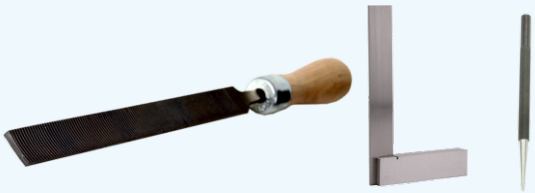

Describe how a hacksaw is used. Include reference to the choice of blade and use of tools such as a scriber, try square and hand file.

JUNIOR HACKSAW

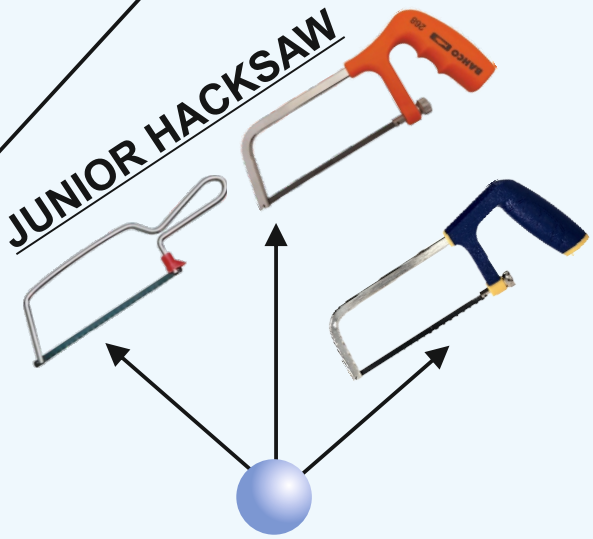

6. When is a junior hacksaw used in preference to a full size hacksaw?

JUNIOR HACKSAW

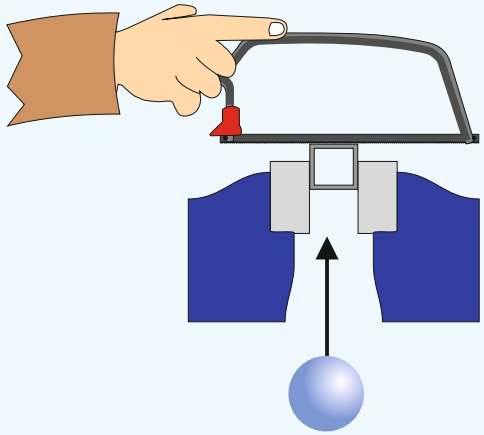

8.

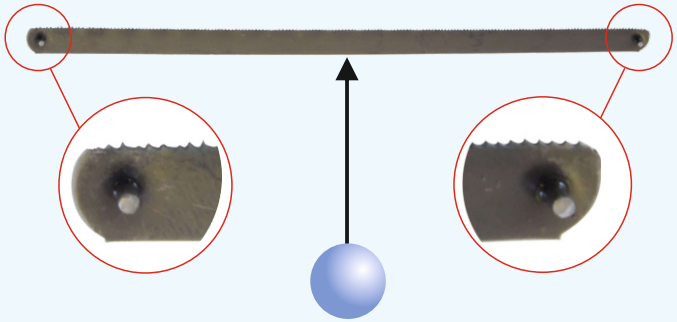

With the aid of a sketch / sketches, explain how a junior hacksaw is used.

7. Describe how you would change the blade of a junior hacksaw? You can include a sketch.

EXTENSION WORK

Describe the use of a Power Hacksaw. Include images / drawings.